Series ZZYY1/4

SET-3

प्रश्न-पत्र कोड
Q.P. Code 32/4/3

रोल नं.
Roll No.

परीक्षार्थी प्रश्न-पत्र कोड को उत्तर-पुस्तिका के मुख-पृष्ठ पर अवश्य लिखें।
Candidates must write the Q.P. Code on the title page of the answer-book.

सामाजिक विज्ञान
SOCIAL SCIENCE

निर्धारित समय : 3 घण्टे | *अधिकतम अंक : 80*
Time allowed : 3 hours | *Maximum Marks : 80*

- कृपया जाँच कर लें कि इस प्रश्न-पत्र में मुद्रित पृष्ठ **21 + एक मानचित्र** हैं।
- प्रश्न-पत्र में दाहिने हाथ की ओर दिए गए प्रश्न-पत्र कोड को छात्र उत्तर-पुस्तिका के मुख-पृष्ठ पर लिखें।
- कृपया जाँच कर लें कि इस प्रश्न-पत्र में **37** प्रश्न हैं।
- **कृपया प्रश्न का उत्तर लिखना शुरू करने से पहले, उत्तर-पुस्तिका में प्रश्न का क्रमांक अवश्य लिखें।**
- इस प्रश्न-पत्र को पढ़ने के लिए 15 मिनट का समय दिया गया है। प्रश्न-पत्र का वितरण पूर्वाह्न में 10.15 बजे किया जाएगा। 10.15 बजे से 10.30 बजे तक छात्र केवल प्रश्न-पत्र को पढ़ेंगे और इस अवधि के दौरान वे उत्तर-पुस्तिका में कोई उत्तर नहीं लिखेंगे।
- Please check that this question paper contains **21** printed pages + **ONE MAP.**
- Q.P. Code given on the right hand side of the question paper should be written on the title page of the answer-book by the candidate.
- Please check that this question paper contains **37** questions.
- **Please write down the Serial Number of the question in the answer-book before attempting it.**
- 15 minute time has been allotted to read this question paper. The question paper will be distributed at 10.15 a.m. From 10.15 a.m. to 10.30 a.m., the students will read the question paper only and will not write any answer on the answer-book during this period.

#

Get More Learning Materials Here : CLICK HERE www.studentbro.in

सामान्य निर्देश :

निम्नलिखित निर्देशों को बहुत सावधानी से पढ़िए और उनका पालन कीजिए :

(i) *इस प्रश्न-पत्र में कुल **37** प्रश्न हैं, **सभी** प्रश्न अनिवार्य हैं।*

(ii) *प्रश्न-पत्र में **छः खण्ड – क, ख, ग, घ, ङ** तथा **च** हैं।*

(iii) ***खण्ड – क** : प्रश्न सं. 1 से 20 तक बहुविकल्पीय प्रकार के प्रश्न हैं। प्रत्येक प्रश्न **1** अंक का है।*

(iv) ***खण्ड – ख** : प्रश्न सं. 21 से 24 तक अति लघु-उत्तरीय प्रकार के प्रश्न हैं। प्रत्येक प्रश्न **2** अंकों का है। प्रत्येक प्रश्न का उत्तर 40 शब्दों से अधिक का नहीं होना चाहिए।*

(v) ***खण्ड – ग** : प्रश्न सं. 25 से 29 लघु-उत्तरीय प्रकार के प्रश्न हैं। प्रत्येक प्रश्न **3** अंकों का है। प्रत्येक प्रश्न का उत्तर 60 शब्दों से अधिक का नहीं होना चाहिए।*

(vi) ***खण्ड – घ** : प्रश्न सं. 30 से 33 दीर्घ-उत्तरीय प्रकार के प्रश्न हैं। प्रत्येक प्रश्न **5** अंकों का है। प्रत्येक प्रश्न का उत्तर 120 शब्दों से अधिक का नहीं होना चाहिए।*

(vii) ***खण्ड – ङ** : प्रश्न सं. 34 से 36 **केस आधारित / स्रोत आधारित** प्रश्न हैं। प्रत्येक प्रश्न में 3 उप प्रश्न हैं। प्रत्येक प्रश्न **4** अंकों का है।*

(viii) ***खण्ड – च** : प्रश्न सं. 37 **मानचित्र कौशल आधारित** है। यह प्रश्न **5** अंकों का, 37 (i) इतिहास से (**2** अंक) और 37 (ii) भूगोल से (**3** अंक) है।*

(ix) *इस प्रश्न-पत्र में समग्र रूप से विकल्प का प्रावधान नहीं है। फिर भी कुछ प्रश्नों में आन्तरिक विकल्प दिए गए हैं। ऐसे प्रश्नों में से केवल **एक** विकल्प का उत्तर लिखना है।*

(x) *इसके अतिरिक्त प्रत्येक खण्ड और प्रश्न के साथ, जहाँ भी आवश्यक है, पृथक से निर्देश दिए गए हैं।*

खण्ड – क
(बहुविकल्पीय प्रश्न) (20×1=20)

1. विश्व में अधिकतर लोग किस प्रकार की सरकार को पसंद करते हैं ? **1**

(a) लोकतांत्रिक

(b) सैन्य

(c) तानाशाही

(d) धर्म आधारित

2. भारत सरकार ने 1991 में व्यापार नियमों को उदार क्यों बनाया ? **1**

(a) सरकार विदेशी मुद्रा को भारतीय मुद्रा के बराबर बनाए रखना चाहती थी।

(b) सरकार पश्चिमी देशों के साथ अच्छे संबंध बनाए रखना चाहती थी।

(c) सरकार चाहती थी कि भारतीय उत्पादक विश्व बाज़ार में प्रतिस्पर्धा करें।

(d) सरकार चाहती थी कि सभी को सामाजिक-आर्थिक न्याय मिले।

Get More Learning Materials Here : CLICK HERE www.studentbro.in

GENERAL INSTRUCTIONS :

Read the following instructions very carefully and follow them :

(i) *This question paper contains **37** questions. **All** questions are compulsory.*

(ii) *Question paper comprises **six** Sections – **A, B, C, D, E** and **F**.*

(iii) ***Section A** – Question no. 1 to 20 are Multiple Choice Questions of **1** mark each.*

(iv) ***Section B** – Question no. 21 to 24 are Very Short Answer Type Questions, carrying **2** marks each. Answer to each question should not exceed 40 words.*

(v) ***Section C** – Question no. 25 to 29 are Short Answer Type Questions, carrying **3** marks each. Answer to each question should not exceed 60 words.*

(vi) ***Section D** – Question no. 30 to 33 are Long Answer Type Questions, carrying **5** marks each. Answer to each question should not exceed 120 words.*

(vii) ***Section E** – Question no. 34 to 36 are **Case based/Source based** questions with three sub questions and are of **4** marks each.*

(viii) ***Section F** – Question no. 37 is **map skill based,** carrying **5** marks with two parts, 37(i) from History (**2** marks) and 37(ii) from Geography (**3** marks).*

(ix) *There is no overall choice in the question paper. However, an internal choice has been provided in few questions. Only **one** of the choices in such questions have to be attempted.*

(x) *In addition to this, separate instructions are given with each section and question, wherever necessary.*

SECTION – A (20×1=20)
(Multiple Choice Questions)

1. Which type of government is likely to be more acceptable to the people in the world ? **1**

(a) Democratic

(b) Military

(c) Dictatorship

(d) Theocratic

2. Why did the Indian government liberalize trade regulations in 1991 ? **1**

(a) Government wanted foreign exchange equivalent to Indian Currency.

(b) Government wanted to maintain good relations with Western Countries.

(c) Government wanted Indian producers to compete in the World Market.

(d) Government wanted to provide socio-economic justice to all.

Get More Learning Materials Here : CLICK HERE www.studentbro.in

3. भारत में निम्नलिखित क्षेत्रकों में से 'सकल घरेलू उत्पाद' में किसकी हिस्सेदारी सर्वाधिक है ? **1**

(a) प्राथमिक

(b) द्वितीयक

(c) तृतीयक

(d) चतुर्थक

4. निम्नलिखित देशों में से किसका मानव विकास सूचकांक में बेहतर स्थान है ? **1**

(a) अफ़गानिस्तान (b) म्यांमार

(c) भारत (d) नेपाल

5. निम्नलिखित में से कौनसा युग्म सही मिलान है ? **1**

(a) जलोढ़ मृदा – जिसमें रेत और सिल्ट होती है।

(b) काली मृदा – जिसमें नमक की मात्रा बहुत अधिक होती है।

(c) शुष्क मृदा – जिसमें क्रिस्टलीय लोहे का प्रसार होता है।

(d) लैटेराइट मृदा – जो लावा प्रवाह से बनी होती है।

6. स्तंभ-1 का मिलान स्तंभ-2 से कीजिए और सही विकल्प का चयन कीजिए : **1**

स्तंभ – 1 (संसाधन)		**स्तंभ – 2 (उदाहरण)**
(I) जैव	1.	कोयला
(II) नवीकरणीय	2.	वन्य-जीव
(III) अनवीकरणीय	3.	सौर-ऊर्जा

विकल्प :

	I	II	III
(a)	1	3	2
(b)	3	2	1
(c)	2	3	1
(d)	1	2	3

7. निम्नलिखित में से कौनसा लौह धातु का उदाहरण है ? **1**

(a) तांबा (b) जस्ता

(c) बॉक्साइट (d) निकल

Get More Learning Materials Here : CLICK HERE www.studentbro.in

3. Which one of the following sectors contribute highest in the GDP of India ? **1**

(a) Primary

(b) Secondary

(c) Tertiary

(d) Quaternary

4. Which of the following countries has better rank in Human Development Index ? **1**

(a) Afghanistan (b) Myanmar

(c) India (d) Nepal

5. Which of the following is correctly matched ? **1**

(a) Alluvial Soil - Consist of sand and silt

(b) Black Soil - Salt content is high

(c) Arid Soil - Diffusion of iron in crystalline

(d) Laterite Soil - Made up of Lava flows

6. Match the column - 1 with column - 2 and choose the correct option : **1**

	Column - 1 (Resources)		**Column - 2 (Example)**
(I)	Biological	1.	Coal
(II)	Renewable	2.	Wildlife
(III)	Non-renewable	3.	Solar Energy

Options :

	I	II	III
(a)	1	3	2
(b)	3	2	1
(c)	2	3	1
(d)	1	2	3

7. Which one of the following is an example of the Ferrous Metal ? **1**

(a) Copper (b) Tin

(c) Bauxite (d) Nickel

Get More Learning Materials Here : CLICK HERE www.studentbro.in

8. निम्नलिखित में से किसने भाप इंजन में सुधार किया ? 1

(a) जेम्स वॉट (b) थॉमस एडिसन

(c) बेंजामिन फ्रैंकलिन (d) अलेक्जैंडर फ्लेमिंग

9. व्यापार के प्रवाह में ऐसे तीन महत्त्वपूर्ण विकास हुए जिन्होंने पूर्व-आधुनिक दुनिया को बहुत छोटा कर दिया। निम्नलिखित विकल्पों में से एक **गलत** की पहचान कीजिए : 1

(a) व्यापार का प्रवाह (b) श्रम का प्रवाह

(c) पूंजी का प्रवाह (d) प्रौद्योगिकी का प्रवाह

10. कैलाशबाशिनी देवी, ताराबाई शिंदे और पंडिता रामाबाई के लेखन के बीच निम्नलिखित में से कौनसा पहलू समान था ? 1

(a) जनता के लिए आर्थिक समानता की मांग की।

(b) महिलाओं के अनुभवों पर प्रकाश डालना।

(c) सांस्कृतिक विरासत के बारे में जागरूक करना।

(d) भारतीयों को उनकी राष्ट्रीय स्वतंत्रता के लिए प्रेरणा।

11. निम्नलिखित को काल-क्रमानुसार व्यवस्थित कीजिए और सही विकल्प का चयन कीजिए : 1

(I) नेपोलियन युद्ध

(II) वियना संधि

(III) स्वतंत्रता के लिए ग्रीक संघर्ष

(IV) ऑटोमन साम्राज्य में स्लाव राष्ट्रवाद

विकल्प :

(a) III, II, I और IV (b) I, II, III और IV

(c) IV, III, II और I (d) IV, II, III और I

12. निम्नलिखित में से किस देश में द्वि-दलीय व्यवस्था है ? 1

(a) चीन (b) रूस

(c) अमेरिका (d) भारत

13. बॉक्स में दी गई जानकारी की सहायता से भारत सरकार की प्रशासनिक व्यवस्था की पहचान कीजिए और सही विकल्प का चयन कीजिए : 1

1. केन्द्र और स्थानीय सरकारों के बीच शक्ति की हिस्सेदारी।
2. राज्य सरकारों को उनके साथ कुछ शक्तियां और राजस्व साझा करने की आवश्यकता होती है।
3. इसे त्रि-स्तरीय सरकार कहा जाता है।

विकल्प :

(a) तानाशाही व्यवस्था (b) एकात्मक संघीय व्यवस्था

(c) विकेन्द्रीकृत व्यवस्था (d) साम्राज्यवादी व्यवस्था

Get More Learning Materials Here : CLICK HERE www.studentbro.in

8. Who among the following improved the steam engine ? **1**

(a) James Watt (b) Thomas Edison

(c) Benjamin Franklin (d) Alexander Fleming

9. There were three important developments that greatly shrank the pre-modern world. Identify the **incorrect** one from the following options : **1**

(a) The flow of trade (b) The flow of labour

(c) The flow of capital (d) The flow of technology

10. Which one of the following aspects was common among the writings of Kailashbashini Debi, Tarabai Shinde and Pandita Ramabai ? **1**

(a) Demanded economic equality for masses.

(b) Highlighted the experiences of women.

(c) Raised awareness about cultural heritage.

(d) Motivated Indians for their national freedom.

11. Arrange the following in chronological order and choose the correct option : **1**

(I) Napoleonic wars

(II) The Treaty of Vienna

(III) Greek Struggle for Independence

(IV) Slav Nationalism in Ottoman Empire

Options :

(a) III, II, I and IV (b) I, II, III and IV

(c) IV, III, II and I (d) IV, II, III and I

12. Which one of the following countries has two party system ? **1**

(a) China (b) Russia

(c) America (d) India

13. Identify the administrative level of Indian Government with the help of the information given in the box and choose the correct option : **1**

1. Power shared between Central to Local Government.
2. The State Governments are required to share some powers and revenue with them.
3. It is called a three tier government.

Options :

(a) Dictatorial System (b) Unitary Federal System

(c) Decentralized System (d) Imperialistic System

Get More Learning Materials Here : CLICK HERE www.studentbro.in

14. स्तंभ – A का मिलान स्तंभ – B से कीजिए और सही विकल्प का चयन कीजिए : **1**

	स्तंभ – A (विषय)		**स्तंभ – B (सूची)**
(I)	बैंक	1.	समवर्ती सूची
(II)	कृषि	2.	संघ सूची
(III)	शिक्षा	3.	राज्य सूची
(IV)	कम्प्यूटर	4.	अवशिष्ट विषय

विकल्प :

	I	II	III	IV
(a)	4	3	1	2
(b)	3	4	1	2
(c)	2	3	1	4
(d)	4	2	1	3

15. नीचे दिए गए प्रश्न में दो कथन, अभिकथन (A) और कारण (R) दिए गए हैं। कथनों को पढ़िए और सही विकल्प का चयन कीजिए : **1**

अभिकथन (A) : श्रीलंका ने 'तमिल' को राज्य की एकमात्र अधिकारिक भाषा के रूप में अपनाया।

कारण (R) : श्रीलंका की सरकार ने बहुसंख्यकपरस्ती के तहत कई कदम उठाए।

विकल्प :

(a) (A) और (R) दोनों सही हैं और (R), (A) की सही व्याख्या है।

(b) (A) और (R) दोनों सही हैं परन्तु (R), (A) की सही व्याख्या नहीं है।

(c) (A) सही है लेकिन (R) गलत है।

(d) (A) गलत है लेकिन (R) सही है।

16. सत्ता के बंटवारे से संबंधित निम्नलिखित कथनों पर विचार कीजिए और सही विकल्प का चयन कीजिए : **1**

(I) बहुसंख्यकवाद लोकतंत्र की वास्तविक आत्मा है।

(II) यह विभिन्न समूहों में संतुलन और सामंजस्य बनाता है।

(III) यह सामाजिक समूहों के बीच संघर्ष की संभावना को कम करता है।

(IV) सत्ता की साझेदारी लोकतंत्र का सार है।

Get More Learning Materials Here : CLICK HERE www.studentbro.in

14. Match column – A with column – B and choose the correct option : **1**

	Column – A (Subjects)		**Column – B (List)**
(I)	Banks	1.	Concurrent List
(II)	Agriculture	2.	Union List
(III)	Education	3.	State List
(IV)	Computer	4.	Residuary Subjects

Options :

	I	II	III	IV
(a)	4	3	1	2
(b)	3	4	1	2
(c)	2	3	1	4
(d)	4	2	1	3

15. Two statements are given below as Assertion (A) and Reason (R). Read the statements and choose the correct option : **1**

Assertion (A) : Sri Lanka adopted 'Tamil' as the official language of the State.

Reason (R) : The Govt. of Sri Lanka adopted a series of majoritarian measures.

Options :

(a) Both (A) and (R) are true and (R) is the correct explanation of (A).

(b) Both (A) and (R) are true but (R) is not the correct explanation of (A).

(c) (A) is true but (R) is false.

(d) (A) is false but (R) is true.

16. Consider the following statements on Power Sharing and choose the correct option : **1**

(I) Majoritarianism is the real spirit of democracy.

(II) It creates balance and harmony in different groups.

(III) It reduces the possibility of conflict among social groups.

(IV) Power sharing is the essence of democracy.

Get More Learning Materials Here : CLICK HERE www.studentbro.in

विकल्प :

(a) I, II और III

(b) II, III और IV

(c) I, III और IV

(d) I, II और IV

17. निम्नलिखित में से कौनसा युग्म सुमेलित है ? **1**

(a) प्राथमिक क्षेत्रक – फूल की खेती करने वाला

(b) द्वितीयक क्षेत्रक – दुग्ध विक्रेता

(c) तृतीयक क्षेत्रक – मछुआरा

(d) विनिर्माण क्षेत्रक – माली

18. निम्नलिखित में से कारखानों के श्रमिकों के विकास का कौनसा एक लक्ष्य है ? **1**

(a) बेहतर वेतन

(b) बेहतर तकनीक

(c) काम के अधिक घंटे

(d) अधिक श्रम कार्य

19. निम्नलिखित आंकड़ों को पढ़िए और नीचे दिए प्रश्न का उत्तर लिखिए : **1**

हरियाणा, केरल और बिहार के कुछ तुलनात्मक आँकड़े			
राज्य	**शिशु मृत्यु दर प्रति हजार व्यक्ति**	**साक्षरता दर %**	**निवल उपस्थिति अनुपात प्रति 100 व्यक्ति**
हरियाणा	30	82	61
केरल	7	94	83
बिहार	32	62	43

हरियाणा का निवल अनुपस्थिति अनुपात कितना है ? सही विकल्प का चयन कीजिए :

(a) 39

(b) 27

(c) 38

(d) 18

Get More Learning Materials Here : CLICK HERE www.studentbro.in

Options :

(a) I, II and III

(b) II, III and IV

(c) I, III and IV

(d) I, II and IV

17. Which one of the following pairs is correctly matched ? **1**

(a) Primary Sector - Flower Cultivator

(b) Secondary Sector - Milk Vendor

(c) Tertiary Sector - Fisherman

(d) Manufacturing Sector - Gardener

18. Which one of the following is a developmental goal of the factory workers ? **1**

(a) Better wages

(b) Better technology

(c) More hours of work

(d) More labour work

19. Read the following data and answer the question that follow : **1**

Some comparative Data on Haryana, Kerala and Bihar

State	Infant Mortality Rate (per thousand person)	Literacy Rate %	Net Attendance Ratio (per 100 person)
Haryana	30	82	61
Kerala	7	94	83
Bihar	32	62	43

How much is the Net Absence Ratio of Haryana ? Choose the appropriate option from the following :

(a) 39

(b) 27

(c) 38

(d) 18

Get More Learning Materials Here : CLICK HERE www.studentbro.in

20. मानव विकास के विषय में निम्नलिखित कथनों को पढ़िए और सही विकल्प का चयन कीजिए : **1**

(I) यह संयुक्त राष्ट्र विकास कार्यक्रम (यूएनडीपी) द्वारा तैयार किया गया एक समग्र सूचकांक है।

(II) इसके मापन के लिए लम्बी उम्र, साक्षरता और प्रति व्यक्ति आय मापदंड हैं।

(III) विकसित और निम्न विकासशील देशों के अनुसार देशों की रैंकिंग की जाती है।

(IV) विश्व बैंक जीवन की गुणवत्ता के आधार पर मानव विकास की रिपोर्ट तैयार करता है।

विकल्प :

(a) I और II

(b) II और III

(c) I और III

(d) II और IV

खण्ड – ख

(अति लघु–उत्तरीय प्रश्न) **(4×2=8)**

21. **(A)** उन दो खेमों और उनके सहयोगी देशों के नाम लिखिए जिनके बीच प्रथम विश्व युद्ध लड़ा गया। **2**

अथवा

(B) स्थिर और प्रवाहमयी विनिमय दरों में अंतर स्पष्ट कीजिए। **2**

22. भारतीय अर्थव्यवस्था में कपड़ा उद्योग का विशिष्ट स्थान क्यों है ? व्याख्या कीजिए। **2**

23. ''हमारे समाज में महिलाएं विभिन्न तरीकों से भेदभाव का सामना करती हैं।'' किन्हीं दो तरीकों की व्याख्या कीजिए। **2**

24. ''अलग-अलग लोगों के विकास के लक्ष्य भिन्न हो सकते हैं।'' उदाहरण के साथ इस कथन की पुष्टि कीजिए। **2**

खण्ड – ग

(लघु–उत्तरीय प्रश्न) **(5×3=15)**

25. जर्मनी के एकीकरण में ऑटो वॉन बिस्मार्क की भूमिका की व्याख्या कीजिए। **3**

Get More Learning Materials Here : CLICK HERE www.studentbro.in

20. Read the following statements about Human Development and choose the correct option : **1**

(I) It is the composite Index prepared by United Nations Development Programme (UNDP).

(II) Parameters to measure it are Longevity, Literacy and Per Capita Income.

(III) Countries are ranked according to Developed and Low Developing countries.

(IV) World Bank also prepares report of Human Development on the basis of Quality of Life.

Options :

(a) I and II

(b) II and III

(c) I and III

(d) II and IV

SECTION – B
(Very Short Answer Questions) (4×2=8)

21. **(A)** State the names and countries of the two hostile groups that turned each other in the First World War. **2**

OR

(B) Differentiate between Fixed and Floating exchange rate. **2**

22. Why does the textile industry occupy unique position in the Indian economy. Explain. **2**

23. "Women face discrimination in various ways in our society." Explain any two ways. **2**

24. "Different persons can have different developmental goals." Support the statement with an example. **2**

SECTION – C
(Short Answer Questions) (5×3=15)

25. Explain the role of Otto Von Bismark in the Unification of Germany. **3**

Get More Learning Materials Here : CLICK HERE www.studentbro.in

26. सूचना प्रौद्योगिकी, वैश्वीकरण से किस प्रकार से जुड़ी है ? व्याख्या कीजिए। 3

27. भारतीय कृषि के विकास के लिए किए गए किन्हीं तीन संस्थागत सुधारों की व्याख्या कीजिए। 3

28. बहुदलीय प्रणाली के गुणों की व्याख्या कीजिए। 3

29. (A) संगठित और असंगठित क्षेत्रकों में विद्यमान रोजगार परिस्थितियों की तुलना कीजिए। 3

अथवा

(B) 'तृतीयक क्षेत्रक' अन्य क्षेत्रकों से किस प्रकार भिन्न है ? व्याख्या कीजिए। 3

खण्ड – घ

(दीर्घ–उत्तरीय प्रश्न) **(4×5=20)**

30. (A) ''देश को एकजुट करने के लिए महात्मा गांधी को नमक एक शक्तिशाली प्रतीक दिखाई दिया।'' सविनय अवज्ञा आंदोलन के संदर्भ में इस कथन का परीक्षण कीजिए। 5

अथवा

(B) समाज के विभिन्न वर्गों में सविनय अवज्ञा आंदोलन की प्रगति की परख कीजिए। 5

31. (A) आधुनिक समय में संचार क्षेत्र में परिवर्तन की तीव्र गति की व्याख्या कीजिए। 5

अथवा

(B) भारतीय अंतर्राष्ट्रीय व्यापार की विशेषताओं की व्याख्या कीजिए। 5

32. (A) ''व्यक्ति की स्वतंत्रता और गरिमा को बढ़ावा देने में लोकतंत्र किसी भी अन्य प्रकार की सरकारों से बहुत बेहतर है।'' तर्कों के साथ कथन की पुष्टि कीजिए। 5

अथवा

(B) ''लोकतंत्र में उत्तरदायी, जिम्मेदार और वैध सरकार का गठन होता है।'' तर्कों के साथ कथन की पुष्टि कीजिए। 5

33. (A) ग्रामीण अर्थव्यवस्था में 'स्वयं सहायता समूहों' की भूमिका को न्यायसंगत ठहराइये। 5

अथवा

(B) ''सस्ता एवं सामर्थ्य के अनुकूल कर्ज़ देश के विकास के लिए अति आवश्यक है।'' इस कथन को न्यायसंगत ठहराइये। 5

Get More Learning Materials Here : CLICK HERE www.studentbro.in

26. How is information technology connected with globalization ? Explain. **3**

27. Explain any three institutional reforms taken for the development of Indian agriculture. **3**

28. Explain the merits of Multi Party System. **3**

29. **(A)** Compare the employment conditions prevailing in the organized and unorganized sector. **3**

OR

(B) Explain how 'Tertiary Sector' is different from other sectors. **3**

SECTION – D
(Long Answer Questions) (4×5=20)

30. **(A)** "Mahatma Gandhi found in salt a powerful symbol that could unite the nation." Examine the statement in context of Civil Disobedience Movement. **5**

OR

(B) Examine the progress of the Civil Disobedience Movement among different strata of society. **5**

31. **(A)** Explain the rapid transformation in the communication sector in the modern times. **5**

OR

(B) Explain the characteristics of International trade of India. **5**

32. **(A)** "Democracy stands much superior to any other forms of governments in promoting dignity and freedom of the individual." Support the statement with arguments. **5**

OR

(B) "Democracy produces an accountable, responsive and legitimate government." Support the statement with arguments. **5**

33. **(A)** Justify the role of 'Self Help Groups' in the rural economy. **5**

OR

(B) "Cheap and affordable credit is crucial for the country's development." Justify the statement. **5**

Get More Learning Materials Here : CLICK HERE www.studentbro.in

खण्ड – ड़
(केस आधारित/स्रोत आधारित प्रश्न) (3×4=12)

34. दिए गए स्रोत को पढ़िए और नीचे दिए प्रश्नों के उत्तर लिखिए :

वर्षा जल संग्रहण

बहुत से लोगों का मानना है कि बहुउद्देशीय परियोजनाओं के अलाभप्रद असर और उन पर उठे विवादों के चलते वर्षाजल संग्रहण तंत्र इनके सामाजिक-आर्थिक और पारिस्थितिक तौर पर व्यवहार्थ विकल्प हो सकते हैं। प्राचीन भारत में उत्कृष्ट जलीय निर्माणों के साथ-साथ जल संग्रहण ढाँचे भी पाए जाते थे। लोगों को वर्षा पद्धति और मृदा के गुणों के बारे में गहरा ज्ञान था। उन्होंने स्थानीय पारिस्थितिकीय परिस्थितियों और उनकी जल आवश्यकतानुसार वर्षाजल, भौमजल, नदी जल और बाढ़ जल संग्रहण के अनेक तरीके विकसित कर लिए थे। पहाड़ी और पर्वतीय क्षेत्रों में लोगों ने 'गुल' अथवा 'कुल' (पश्चिमी हिमालय) जैसी वाहिकाएँ, नदी की धारा का रास्ता बदलकर खेतों में सिंचाई के लिए बनाई हैं। पश्चिमी भारत, विशेषकर राजस्थान में पीने का जल एकत्रित करने के लिए 'छत वर्षा जल संग्रहण' का तरीका आम था। पश्चिम बंगाल में बाढ़ के मैदान में लोग अपने खेतों की सिंचाई के लिए बाढ़ जल वाहिकाएँ बनाते थे। शुष्क और अर्धशुष्क क्षेत्रों में खेतों में वर्षा जल एकत्रित करने के लिए गड्ढे बनाए जाते थे ताकि मृदा को सिंचित किया जा सके और संरक्षित जल को खेती के लिए उपयोग में लाया जा सके। राजस्थान के जिले जैसलमेर में 'खादीन' और अन्य क्षेत्रों में 'जोहड़' इसके उदाहरण हैं।

(I) जल संचयन प्रणाली एक लाभप्रद विकल्प क्यों है ? **1**

(II) 'छत वर्षा जल संग्रहण' की प्रक्रिया का वर्णन कीजिए। **1**

(III) जल संरक्षण के लिए प्राचीन भारत में अपनाई गई किन्हीं दो विधियों का उल्लेख कीजिए। **2**

35. दिए गए स्रोत को पढ़िए और नीचे दिए प्रश्नों के उत्तर लिखिए :

भारत की भाषायी विविधता

भारत में कितनी भाषाएँ हैं ? इसका जवाब इस बात पर निर्भर करता है कि आप भाषाओं की गिनती किस तरह करते हैं। इस बारे में अधिकृत नवीनतम सूचना 2011 की जनगणना के आँकड़ों से हासिल होती है। इस जनगणना में लोगों ने 1300 से ज़्यादा अलग-अलग भाषाओं को अपनी मातृभाषा के रूप में दर्ज कराया था। इन भाषाओं को कुछ प्रमुख भाषाओं के साथ समूहबद्ध कर दिया जाता है। जैसे - भोजपुरी, मगधी, बुंदेलखंडी, छत्तीसगढ़ी, राजस्थानी और ऐसी ही दूसरी भाषाओं को हिंदी के अंदर जोड़ लिया जाता है। ऐसी समूहबद्धता के बाद भी जनगणना में 121 प्रमुख भाषाएँ पाई गईं। इनमें से 22 भाषाओं को भारतीय संविधान की आठवीं अनुसूची में रखा गया है और इसी कारण इन्हें अनुसूचित भाषाएं कहा जाता है। बाकी को गैर-अनुसूचित भाषा कहते हैं। भाषा के हिसाब से भारत दुनिया का संभवतः सबसे ज़्यादा विविधता वाला देश है।

Get More Learning Materials Here : CLICK HERE www.studentbro.in

SECTION – E
(Case Based/Source Based Questions) **(3×4=12)**

34. Read the given source and answer the questions that follow :

RAINWATER HARVESTING

Many thought that given the disadvantages and rising resistance against the multi purpose projects, water harvesting system was a viable alternative, both socio-economically and environmentally. In ancient India, along with the sophisticated hydraulic structures, there existed an extraordinary tradition of water harvesting system. People had in-depth knowledge of rainfall regimes and soil types and developed wide ranging techniques to harvest rainwater, groundwater, river water and flood water in keeping with the local ecological conditions and their water needs. In hill and mountainous regions, people built diversion channels like the 'guls' or 'kuls' of the Western Himalayas for agriculture. 'Rooftop rainwater harvesting' was commonly practised to store drinking water, particularly in Rajasthan. In the flood plains of Bengal, people developed inundation channels to irrigate their fields. In arid and semi-arid regions, agricultural fields were converted into rain fed storage structures that allowed the water to stand and moisten the soil like the 'khadins' in Jaisalmer and 'Johads' in other parts of Rajasthan.

(I) Why is water harvesting system a viable alternative ? **1**

(II) Describe the process of 'rooftop rainwater harvesting.' **1**

(III) Mention any two methods adopted by ancient India for water conservation. **2**

35. Read the given source and answer the questions that follow :

Language Diversity of India

How many languages do we have in India ? The answer depends on how one counts it. The latest information that we have is from the Census of India held in 2011. This census recorded more than 1300 distinct languages which people mentioned as their mother tongues. These languages were grouped together under some major languages. For example languages like Bhojpuri, Magadhi, Bundelkhandi, Chhattisgarhi, Rajasthani and many others were grouped together under 'Hindi'. Even after this grouping, the Census found 121 major languages. Of these 22 languages are now included in the Eighth Schedule of the Indian Constitution and are therefore called 'Scheduled Languages'. Others are called 'Non-Scheduled Languages'. In terms of languages, India is perhaps the most diverse country in the world.

Get More Learning Materials Here : CLICK HERE www.studentbro.in

(I) भारत में भाषायी विविधता के महत्त्व को स्पष्ट कीजिए। **1**

(II) अनुसूचित और गैर-अनुसूचित भाषाओं में अंतर स्पष्ट कीजिए। **1**

(III) 'भाषाओं के संयोजन ने देश को एक सांस्कृतिक इकाई में एकजुट किया है।' इस कथन की उदाहरण सहित व्याख्या कीजिए। **2**

36. दिए गए स्रोत को पढ़िए और नीचे दिए प्रश्नों के उत्तर लिखिए :

अख़बार क्यों ?

'पूना के कृष्णाजी त्रिम्बक राणाडे मराठी का एक अख़बार निकालना चाहते हैं, जिसमें स्थानीय दिलचस्पी की तमाम उपयोगी ख़बरों को जगह मिल सके। इसमें सार्वजनिक उपयोगिता, वैज्ञानिक अन्वेषण के अलावा प्राक्-विद्या, सांख्यिकी, जिज्ञासाओं, देश के विभिन्न हिस्सों के बारे में आमतौर पर, और दक्कन पर ख़ासतौर पर जानकारियाँ होंगी... ऐसे तमाम लोगों से मदद और संरक्षण का निवेदन है, जो ज्ञान के प्रसार और जनकल्याण के इच्छुक हैं।'

बॉम्बे टेलीग्राफ़ एंड कोरियर, 6 जनवरी, 1849

'देसी अख़बारों और राजनीतिक सभाओं की वही भूमिका होती है, जो इंग्लैण्ड के हाउस ऑफ़ कॉमन्स में विपक्ष की होती है। यानी कि वह सरकारी नीतियों की आलोचनात्मक समीक्षा कर, लोगों के हित साधने में अक्षम हिस्सों को निकालें और सुधार करें, तथा उनको तेज़ी से लागू करने का काम करें।

इन सभाओं को चाहिए कि वे देश के ख़ास मुद्दों पर नाना तरह की सूचनाएँ जमा करें और क्या संभव और वांछित सुधार हैं, वह बताएँ, इन कार्यों का काफ़ी असर होगा।'

नेटिव ओपिनियन, 3 अप्रैल, 1870

(I) कृष्णाजी द्वारा समाचार-पत्र प्रकाशित करने के मुख्य कारण को स्पष्ट कीजिए। **1**

(II) स्थानीय समाचार-पत्र और राजनीतिक संघ के कार्य को विपक्ष की भूमिका के समान कैसे देखा गया ? **1**

(III) 19वीं शताब्दी के दौरान समाचार-पत्रों की लोकप्रियता के कारणों का विश्लेषण कीजिए। **2**

Get More Learning Materials Here : CLICK HERE www.studentbro.in

(I) Explain the importance of language diversity in India. **1**

(II) Differentiate between Scheduled and Non-Scheduled Languages. **1**

(III) 'The fusion of languages has united the country into one cultural entity.' Explain the statement with an example. **2**

36. Read the given source and answer the questions that follow :

WHY NEWSPAPERS ?

'Krishnaji Trimbuck Ranade inhabitant of Poona intends to publish a Newspaper in the Marathi Language with a view of affording useful information on every topic of local interest. It will be open for free discussion on subjects of general utility, scientific investigation and the speculations connected with the antiquities, statistics, curiosities, history and geography of the country and of the Deccan especially... the patronage and support of all interested in the diffusion of knowledge and Welfare of the People is earnestly solicited.'

Bombay Telegraph and Courier, 6 January, 1849

'The task of the native newspapers and political associations is identical to the role of the Opposition in the House of Commons in Parliament in England. That is of critically examining government policy to suggest improvements, by removing those parts that will not be to the benefit of the people, and also by ensuring speedy implementation. These associations ought to carefully study the particular issues, gather diverse relevant information on the nation as well as on what are the possible and desirable improvements, and this will surely earn it considerable influence.'

Native Opinion, 3 April, 1870

(I) Explain the main reason of publishing newspaper by Krishnaji ? **1**

(II) How was the task of native newspaper and political association seen identical to the role of opposition ? **1**

(III) Analyze the reasons of popularity of newspapers during 19th century. **2**

Get More Learning Materials Here : CLICK HERE www.studentbro.in

खण्ड – च

(मानचित्र कौशल आधारित प्रश्न) **(2+3=5)**

37. (i) भारत के दिए गए राजनीतिक रेखा-मानचित्र पर दो स्थानों A और B को अंकित किया गया है। उन्हें दी गई जानकारी की सहायता से पहचानिए और उनके पास खींची गई रेखाओं पर उनके सही नाम लिखिए।

(a) वह स्थान जहां महात्मा गांधी ने नील की खेती करने वाले किसानों के लिए सत्याग्रह शुरू किया था। **1**

(b) वह स्थान जहां भारतीय राष्ट्रीय काँग्रेस का दिसम्बर, 1920 में अधिवेशन हुआ। **1**

(ii) भारत के इसी रेखा-मानचित्र पर निम्नलिखित में से किन्हीं **तीन** को उपयुक्त चिह्नों से दर्शाइये और उनके नाम लिखिए:

(a) टिहरी बांध **1**

(b) नरोरा परमाणु ऊर्जा केन्द्र **1**

(c) पुणे सॉफ्टवेयर टेक्नोलॉजी पार्क **1**

(d) हल्दिया समुद्री पत्तन **1**

नोट : निम्नलिखित प्रश्न केवल दृष्टिबाधित परीक्षार्थियों के लिए प्रश्न संख्या 37 के स्थान पर हैं। **(5×1=5)**

किन्हीं पांच के उत्तर लिखिए :

(i) उस स्थान का नाम लिखिए, जहाँ भारतीय राष्ट्रीय काँग्रेस का दिसम्बर, 1920 में अधिवेशन हुआ था। **1**

(ii) उस स्थान का नाम लिखिए, जहाँ महात्मा गांधी ने नील की खेती करने वाले किसानों के लिए सत्याग्रह शुरू किया था। **1**

(iii) उस राज्य का नाम लिखिए, जहाँ नरोरा परमाणु संयंत्र स्थित है। **1**

(iv) उस राज्य का नाम लिखिए, जहाँ टिहरी बांध स्थित है। **1**

(v) उस राज्य का नाम लिखिए, जहाँ मुंबई सॉफ्टवेयर टेक्नोलॉजी पार्क स्थित है। **1**

(vi) उस राज्य का नाम लिखिए, जहां हल्दिया समुद्री पत्तन स्थित है। **1**

Get More Learning Materials Here : CLICK HERE www.studentbro.in

SECTION – F
(Map Skill Based Questions) (2+3=5)

37. (i) Two places A and B have been marked on the given political outline map of India. Identify them with the help of given information and write their correct names on the lines drawn near them.

(a) The place where Mahatma Gandhi started Satyagraha for Indigo peasants. **1**

(b) The place where the session of Indian National Congress held in December, 1920. **1**

(ii) On the same outline map of India locate and label any **three** of the following with suitable symbols :

(a) Tehri Dam **1**

(b) Naraura Atomic Power Station **1**

(c) Pune Software Technology Park **1**

(d) Haldia Sea Port **1**

Note : The following questions are only for the Visually Impaired Candidates in lieu of question no. 37. **(5×1=5)**

ATTEMPT ANY FIVE :

(i) Name the place where the session of Indian National Congress was held in December, 1920. **1**

(ii) Name the place where Mahatma Gandhi started Satyagraha for Indigo peasants. **1**

(iii) Name the State where Naraura Nuclear Plant is located. **1**

(iv) Name the State where Tehri Dam is located. **1**

(v) Name the State where Mumbai Software Technology Park is located. **1**

(vi) Name the State where Haldia Sea Port is located. **1**

Get More Learning Materials Here : CLICK HERE www.studentbro.in

Get More Learning Materials Here : CLICK HERE www.studentbro.in

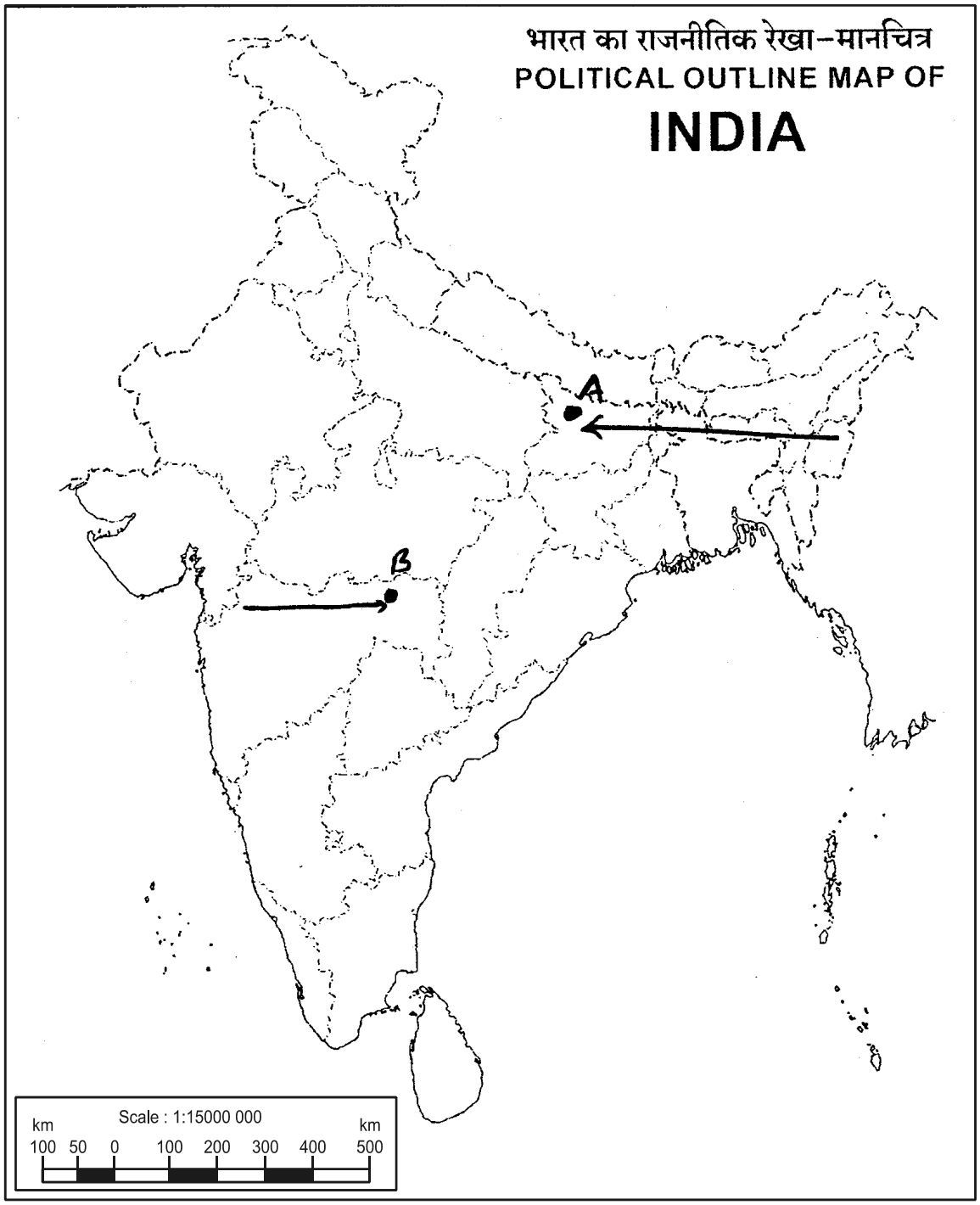

प्रश्न सं. 37 के लिए मानचित्र

Map for Q. No. 37

Cut Here यहाँ से काटें Cut Here यहाँ से काटें Cut Here यहाँ से काटें

Get More Learning Materials Here : CLICK HERE www.studentbro.in

Get More Learning Materials Here : CLICK HERE www.studentbro.in

Marking Scheme
Strictly Confidential
(For Internal and Restricted use only)
Secondary School Examination,2023
SUBJECT SOCIAL SCIENCE (SUBJECT CODE 087)
(PAPER CODE 32/4/3)

General Instructions: -

1	You are aware that evaluation is the most important process in the actual and correct assessment of the candidates. A small mistake in evaluation may lead to serious problems which may affect the future of the candidates, education system and teaching profession. To avoid mistakes, it is requested that before starting evaluation, you must read and understand the spot evaluation guidelines carefully.
2	**"Evaluation policy is a confidential policy as it is related to the confidentiality of the examinations conducted, Evaluation done and several other aspects. Its' leakage to public in any manner could lead to derailment of the examination system and affect the life and future of millions of candidates. Sharing this policy/document to anyone, publishing in any magazine and printing in News Paper/Website etc may invite action under various rules of the Board and IPC."**
3	Evaluation is to be done as per instructions provided in the Marking Scheme. It should not be done according to one's own interpretation or any other consideration. Marking Scheme should be strictly adhered to and religiously followed. **However, while evaluating, answers which are based on latest information or knowledge and/or are innovative, they may be assessed for their correctness and due marks be awarded to them. In class-X, while evaluating two competency-based questions, please try to understand given answer and even if reply is not from marking scheme but correct competency is enumerated by the candidate, due marks should be awarded.**
4	The Marking scheme carries only suggested value points for the answers These are in the nature of Guidelines only and do not constitute the complete answer. The students can have their own expression and if the expression is correct, the due marks should be awarded accordingly.
5	The Head-Examiner must go through the first five answer books evaluated by each evaluator on the first day, to ensure that evaluation has been carried out as per the instructions given in the Marking Scheme. If there is any variation, the same should be zero after delibration and discussion. The remaining answer books meant for evaluation shall be given only after ensuring that there is no significant variation in the marking of individual evaluators.
6	Evaluators will mark(√) wherever answer is correct. For wrong answer CROSS 'X" be marked. Evaluators will not put right (✓) while evaluating which gives an impression that answer is correct and no marks are awarded. **This is most common mistake which evaluators are committing.**
7	If a question has parts, please award marks on the right-hand side for each part. Marks awarded for different parts of the question should then be totaled up and written in the left-hand margin and encircled. This may be followed strictly.
8	If a question does not have any parts, marks must be awarded in the left-hand margin and encircled. This may also be followed strictly.
9	If a student has attempted an extra question, answer of the question deserving more marks should be retained and the other answer scored out with a note **"Extra Question"**.

Get More Learning Materials Here : CLICK HERE www.studentbro.in

10	No marks to be deducted for the cumulative effect of an error. It should be penalized only once.
11	A full scale of marks 80 (example 0 to 80/70/60/50/40/30 marks as given in Question Paper) has to be used. Please do not hesitate to award full marks if the answer deserves it.
12	Every examiner has to necessarily do evaluation work for full working hours i.e., 8 hours every day and evaluate 20 answer books per day in main subjects and 25 answer books per day in other subjects (Details are given in Spot Guidelines).This is in view of the reduced syllabus and number of questions in question paper.
13	Ensure that you do not make the following common types of errors committed by the Examiner in the past:- ● Leaving answer or part thereof unassessed in an answer book. ● Giving more marks for an answer than assigned to it. ● Wrong totaling of marks awarded on an answer. ● Wrong transfer of marks from the inside pages of the answer book to the title page. ● Wrong question wise totaling on the title page. ● Wrong totaling of marks of the two columns on the title page. ● Wrong grand total. ● Marks in words and figures not tallying/not same. ● Wrong transfer of marks from the answer book to online award list. ● Answers marked as correct, but marks not awarded. (Ensure that the right tick mark is correctly and clearly indicated. It should merely be a line. Same is with the X for incorrect answer.) ● Half or a part of answer marked correct and the rest as wrong, but no marks awarded.
14	While evaluating the answer books if the answer is found to be totally incorrect, it should be marked as cross (X) and awarded zero (0)Marks.
15	Any un assessed portion, non-carrying over of marks to the title page, or totaling error detected by the candidate shall damage the prestige of all the personnel engaged in the evaluation work as also of the Board. Hence, in order to uphold the prestige of all concerned, it is again reiterated that the instructions be followed meticulously and judiciously.
16	The Examiners should acquaint themselves with the guidelines given in the "**Guidelines for spot Evaluation**" before starting the actual evaluation.
17	Every Examiner shall also ensure that all the answers are evaluated, marks carried over to the title page, correctly totaled and written in figures and words.
18	The candidates are entitled to obtain photocopy of the Answer Book on request on payment of the prescribed processing fee. All Examiners/Additional Head Examiners/Head Examiners are once again reminded that they must ensure that evaluation is carried out strictly as per value points for each answer as given in the Marking Scheme.

Get More Learning Materials Here : CLICK HERE www.studentbro.in

Paper Code 32/4/3

MARKING SCHEME

Class -X SOCIAL SCIENCE (087)

M.M-80

Q.NO	Value Point	
	Section – A **(Multiple Choice Questions)**	**1X20=20**
1	**(a)** Democratic Pg.64	**1**
2	**(c)** Govt. wanted Indian producers to compete in the world Market. Pg.64	**1**
3	**(c)** Tertiary Pg.24	**1**
4	**(c)** India Pg.13	**1**
5	**(a)** Alluvial soil – Consist of sand and silt Pg.07	**1**
6	**(c)** I-2, II-3, III-1 Pg.50-54	**1**
7	**(d)** Nickel Pg.43	**1**
8	**(a)** James Watt Pg.84	**1**
9	**(d)** Flow of Technology Pg.53	**1**
10	**(b)** Highlighted the experiences of women. Pg.124	**1**
11	**(b)** I, II, III and IV Pg.3-23	**1**
12	**(c)** America Pg.25	**1**
13	**(c)** Decentralized System Pg.24	**1**
14	**(c)** I-2, II-3, III-1, and IV-4 Pg.16-17	**1**
15	**(d)** A is false but R is true Pg.03	**1**
16	**(b)** II, III & IV Pg.06	**1**
17	**(a)** Primary Sector – Flower Cultivator Pg.21	**1**
18	**(a)** Better wages Pg.04	**1**
19	**(a)** 39 Pg.10	**1**

Get More Learning Materials Here : CLICK HERE www.studentbro.in

20	**(a)** I & II Pg.13	**1**
	Section – B **(Very Short Answer Questions)**	**4x2=8**
21	**(A) State the names and countries of the two hostile groups that turned each other in the First World War.** (i) On the one side were 'the Allies' (Triple Alliance- Britain, France and Russia). (ii) On the opposite side were 'the Central Powers' (Triple Entente – Germany, Austria – Hungry and Ottoman Turkey). Pg.68 **OR** **(B) Differentiate between Fixed and Floating Exchange rate.** (i) Fixed Exchange rates- when exchange rates are fixed and governments intervened to prevent movements in them. (ii) Flexible or Floating Exchange rates – These rates fluctuate depending on demand and supply of currencies in foreign exchange markets, in principle without interference by governments. Pg.77	**1+1=2** **1+1=2**
22	**Why does the textile industry occupy unique position in the Indian economy. Explain.** (i) It contributes significantly to industrial production. (ii) It generates large scale employment. (iii) It brings in foreign exchange earnings. (iv) It contributes significantly in GDP. (v) Any other relevant point. Any two point to be explained. Pg.60	**2X1=2**
23	**"Women face discrimination in various ways in our society." Explain any two ways.** i Some Parents prefer to spend more resources for their sons rather than for their daughters. ii Many women often face domestic violence. iii Many a times highly paid valued jobs are very less for women. iv In many areas of work in private sectors women are not provided equal wages to men. v Any other relevant point Any two points to be explained. Pg.31	**2X1=2**
24	**"Different persons can have different developmental goals." Support the statement with an example.** It is true that different persons have different developmental goal. i Each person seeks different things that are important for him/her.	**2**

Get More Learning Materials Here : CLICK HERE www.studentbro.in

	ii The economic, social, and cultural needs of every person are different and so the goals are different. iii Sense of freedom and security are important for few and for others income is the most important aspect. iv Sometimes two persons or group of persons may seek thing which are conflicting. v. Any other examples can also be considered. To be assessed as a whole. Pg-5-6	
	Section – C **(Short Answer Questions)**	**5x3=15**
25	**Explain the role of Otto Van Bismarck the Unification of Germany.** (i) Prussia took on the leadership of the movement for national unification. Its chief minister, Otto Van Bismarck, was the architect of this process, carried out with the help of Prussian army and bureaucracy. (ii) Three wars over Seven years – With Austria, Denmark and France – ended in Prussian victory and completed the process of unification. (iii) In January 1871, the Prussian King, William – I, was proclaimed German Emperor in a ceremony held in Versailles. (iv) In 1871 an assembly comprising the princes of the German States, representatives of the army, important Prussian minister including the Chief Minister Otto Van Bismarck gathered in the Hall of Mirrors in the Palace of Versailles to proclaim the new German Empire headed by Kaiser William – I of Prussia. (v) Any other relevant point Any three point to be explained. Pg.19	**3x1=3**
26	**How is information Technology connected with Gloabalization? Explain.** i Technology in the areas of telecommunications, computers, Internet has been changing rapidly. ii Telecommunication facilities (telegraph, telephone including mobile phones, fax) are used to contact one another around the world. iii This has been facilitated by satellite communication devices. iv Provision of internet facility where one can obtain and share information. v IT has played a major role in spreading out production of services across countries. vi Designing, printing e – banking facilities are also in this domain. vii Instant electronic mail (e-mail) and talk (voice mail) are available across the world at negligible costs. viii Any other relevant point	**3x1=3**

Get More Learning Materials Here : CLICK HERE www.studentbro.in

	Any three points to be explained. Pg.63	
27	**Explain any three institutional reforms taken for the development of Indian agriculture.** i Provision for crop insurance against drought, flood, cyclone, fire, and disease. ii Establishment of Grameen Banks, Cooperative Societies, and Banks for providing loan facilities to the farmers at lower rates of interest. iii Kissan Credit Card (KCC) iv Personal Accident Insurance Scheme (PAIS). v Special Weather Bulletins and agricultural programmes for farmers. vi The government has also announced Minimum Support Price, remunerative and procurement prices for important crops. vii Check the exploitation of farmers by speculators and middlemen. viii Any other relevant point Any three points to be explained. Pg. 38	**3x1=3**
28	**Explain the merits of Multi-Party System.** (i) If several parties compete for power and more than two parties have a reasonable chance of coming to power is called multi – party system. (ii) Multi-party system accommodates the social and geographical diversity that is the reason India has adopted this system. (iii) In this system many times the government is formed by various parties coming together in a coalition, representing various section of the society. (iv) In multi-party system there is less chance of electoral dictatorship. (v) Any other relevant point. Any three points to be explained. Pg.51	**3x1=3**
29	**(A) Compare the employment conditions prevailing in the organized and unorganized Sector.** (i) Organized sectors are registered by the government while unorganized sectors are not registered. (ii) In organized sector rules and regulation are followed while though there are rules and regulation for unorganized sector they are not followed. (iii) Workers in organized sector enjoy security of employment while in unorganized sector there is no security of job. (iv) In organized sector there is fixed hours of work and If a worker works for more time he/she get overtime payment but in unorganized sector it depends on management.	**3x1=3**

Get More Learning Materials Here : CLICK HERE www.studentbro.in

	(v) In organized sector there are several benefits like Provident fund, paid leave, grauatiy etc. which are not covered in the unorganized Sector. (vi) Any other relevant point. Any three points to be explained. Pg. 30-31 **OR** **(B) Explain how "Tertiary Sector" is different from other sectors.** (i) Tertiary Sector is a service sector while the primary and secondary sectors are based on production of goods. (ii) Tertiary sector helps in the performance of primary and secondary sectors for example without transport facilities primary and secondary sectors cannot perform well. (iii) Development of tertiary sector like information technology is a prerequisite for the development of primary and secondary sectors. (iv) Any other relevant point. Any three point to be explained. Pg. 20	**3x1=3**
	Section – D **(Long Answer Questions)**	**4x5=20**
30	**(A) "Mahatma Gandhi found in salt a powerful symbol that could unite the nation." Examine the statement in context of Civil Disobedience Movement.** (i) Salt was something consumed by the rich and the poor alike. (ii) It was one of the most essential items of food. (iii) The tax on salt and the government monopoly over its production revealed the most oppressive face of British rule. (iv) Irwin was unwilling to negotiate. So Mahatma Gandhi started his famous Salt March accompanied by his trusted volunteers from Sabarmati to Dandi. (v) Thousands came to hear Mahatma Gandhi views on Satyagraha and Swaraj. (vi) Mahatma Gandhi urged people to peacefully defy the British. (vii) At Dandi, he along-with followers violated the law, manufactured salt by boiling sea water. (viii) This marked the beginning of the Civil Disobedience Movement. (ix) Any other relevant points. Any Five points to be explained. Pg.39	**5X1=5**

Get More Learning Materials Here : CLICK HERE www.studentbro.in

	OR **(B) Examine the progress of the Civil Disobedience Movement among different strata of society.** (i) In the countryside: rich peasant communities like the patidars of Gujarat and Jats of UP were active in the movement. They were hard hit by the trade depression and found it impossible to pay the government's revenue demand. (ii) Poor Peasants: Many poor peasants were tenants cultivating the rented land from landlords. Depression made it difficult for them to pay the rents. They wanted the unpaid rents to the landlords to remit. (iii) Merchants and Industralists: They opposed the colonial policies that restricted business activities. They wanted protection against imports of foreign goods and a rupee – sterling foreign exchange ratio that would discourage imports. (iv) Industrial workers: Industrial working class did not participate enthusiastically in Nagpur. They organized movements against low wagers and poor working condition. There were strikes by railway workers and dock workers. (v) Women: women participated in protest marches, manufactured salt and picketed foreign clothes and liquor shops. Many went to Jail. (vi) Any other relevant points. Any five points to be examined. Pg.41-43	**5X1=5**
31	**(A) Explain the rapid transformation in the communication sector in the modern times.** (i) Long distance communication is far easier without physical movement of the communicator or receiver. (ii) Personal communication and mass communication including television, radio, press, films, etc. are the major means of communication in the country. (iii) The Indian Postal Network is the largest in the world. It handles parcels as well as personal written communications. (iv) Cards and envelopes are considered first-class mail and are airlifted between stations covering both land and air. The second-class mail includes book packets, registered newspapers and periodicals. They are carried by surface mail, covering land and water transport. (v) To facilitate quick delivery of mails in large towns and cities, six mail channels have been introduced recently. They are called Rajdhani Channel, Metro Channel, Green Channel, Business Channel, Bulk Mail Channel and Periodical Channel. India has one of the largest telecom networks in Asia.	**5X1=5**

Get More Learning Materials Here : CLICK HERE www.studentbro.in

	(vi) Excluding urban places, more than two-thirds of the villages in India have already been covered with Subscriber Trunk Dialling (STD) telephone facility. (vii) India publishes a large number of newspapers and periodicals. (viii) Mass – communications also includes radio, TV, Magazines, Books, journals and films. (ix) Satellite communications has facilitated the communication. (x) Any other relevant point Any five points to explained. Pg. 78 **OR** **(A) Explain the characteristics of International trade of India.** (i) India has trade relation with all the major trading blocks and geographical regions of the world. (ii) In India after Liberalization and globalization the characteristics of International trade of India has witnessed a major change. (iii) With the FDI, disinvestment, SEZ, expansion of MNCs, international trade has been expanded. (iv) Exchange of commodities and goods has been super ceded by the exchange of information and knowledge. (v) India has emerged as a software giant at the international level. (vi) It is earning large foreign exchange through the export of Information Technology. (vii) Tourism as also considered as a part of international trade. (viii) Advancement of International trade of a county is an index to its economic prosperity. (ix) Exports and Imports are important component of this trade. (x) Any other relevant point Any Five Points to be explained. Pg.80	**5X1=5**

Get More Learning Materials Here : CLICK HERE www.studentbro.in

32	**(A) 'Democracy stands much superior to any other form of government in promoting dignity and freedom of the individual'. Support the statement with suitable arguments.** i Every individual wants respect from fellow beings. ii The passion for respect and freedom are the basis of democracy. iii Respect to and equal treatments of women are necessary ingredients of a democratic society. iv Democracy in India has strengthened the claims of the disadvantaged and discriminated for equal status and equal opportunity. v Democracy values rights. vi It enhances the dignity of the individual. vii Democracy has the ability to handle social differences, divisions and conflicts. viii Any other relevant point. Any five points to be explained. Pg. 71 **OR** **(B) "Democracy produces an accountable, responsive and legitimate government." Support the statement with argument.** i The democratic government develops mechanisms for citizens to hold the government accountable and mechanisms for citizens to take part in decision-making. ii Democracy is based on the idea of deliberation and negotiations. iii Regular, free and fair election. iv Open public debate on major policies and legislations. v Citizens have right to information about government and its functioning. vi It promotes equality among citizens. vii It provides a method to resolve conflicts. viii It gives respect to the integrity of people. ix Equal treatment of women are necessary ingredients of a democratic society x Democracy is responsive to the needs of the people. xi Democracy gives moral force to individual freedom and dignity. xii Democracy promotes equal status and equal opportunity to the disadvantaged.	**5X1=5** **5X1=5**

Get More Learning Materials Here : CLICK HERE www.studentbro.in

	xiii It is transparent as whatever policies govt. is forming, the knowledge of the same is there with the people also. xiv A democratic government is a legitimate government. xv They accommodate differences xvi Any other relevant point Any five points to be explained. Pg.65	
33	**(A) Justify the role of Self-Help Groups in the rural economy.** i SHGs help the rural poor, in particular women. ii A typical SHG has 15-20 members, usually belonging to one neighbourhood, who meet and save regularly. Saving per member varies from Rs 25 to Rs 100 or more, depending on the ability of the people to save. Members can take small loans from the group itself to meet their needs. iii The group charges interest on these loans but this is still less than what the moneylender charges. After a year or two, if the group is regular in savings, it becomes eligible for availing loan from the bank. iv Loan is sanctioned in the name of the group and is meant to create self-employment opportunities for the members. v For instance, small loans are provided to the members for releasing mortgaged land, for meeting working capital needs (e.g. buying seeds, fertilizers, raw materials like bamboo and cloth), for housing materials, for acquiring assets like sewing machine, handlooms, cattle, etc. vi Most of the important decisions regarding the savings and loan activities are taken by the group members. The group decides as regards the loans to be granted – the purpose, amount, interest to be charged, repayment schedule, etc. vii Rural household face a problem of getting loan from the formal sector due to the lack of collateral. viii Self Help Group helps the poor household in getting loans easily and prevents them from falling under the clutches of moneylenders. ix Any other relevant points. Any five points to be explained Pg.50-51 **OR**	**5X1=5**

Get More Learning Materials Here : CLICK HERE www.studentbro.in

	(B) "Cheap and affordable credit is crucial for the country's development." Justify the statement. i Cheap and affordable credit would lead to higher income. ii If the credit is affordable then many people could borrow variety of needs. iii People could grow crops, do business, set up small scale industries, etc. iv People could set up new industries or trade in goods. v Banks and Cooperatives should increase their lending particularly in the rural areas, so that the dependence on informal sources of credit reduces. vi It is also necessary that everyone receives these loans. vii It is important that the formal credit is distributed more equally so that the poor can benefit from the cheaper loans. viii Any other relevant point Any five points to be explained. PG- 43-44	**5X1=5**
	Section – E **(Case Based/Source Questions)**	**3x4=12**
34	**RAINWATER HARVESTING** **Read the given source and answer the questions that follow:** **PG-29** **34.1 Why is water harvesting system a viable alternative ?** **(1)** i It is an inexpensive method of conservation of water. ii Common people can also afford it. iii Water harvesting techniques are environmentally friendly. iv Any other relevant points. Any one point to be described. **34.2 Describe the process of roof-top rainwater harvesting system.** **(1)** (i) Rooftop rainwater is collected using a PVC pipe. (ii) Filtered using sand and bricks. (iii) Underground pipe takes water to sump for immediate usage. (iv) Excess water from the sump is taken to the well (v) Water from the well recharge the underground (vi) Take water from the well (vii) Any other way of description may be considered. Any one point to be explained.	**1+1+2=4**

Get More Learning Materials Here : CLICK HERE www.studentbro.in

	34.3 Mention any two methods adopted by the ancient India for water conservation. **(2)** i Hydraulic structures ii In hilly regions people-built diversion channels like the guls or kuls for agriculture. iii Roof-top rainwater harvesting was practised in Rajasthan. iv In the flood plains of Bengal people developed inundation channels to irrigate their fields. v Khadins, Johads and Tanks are the forms of rainwater harvesting practised in Rajasthan. vi Any other relevant point Any two point to be explained.	
35	**LANGUAGE DIVERSITY OF INDIA** **Read the given source and answer the questions that follow:** **Pg.22**	
	35.1 Explain the importance of language diversity in India. **(1)** According to the Census of India (2011), there were 121 major languages in India with 1599 other languages. A total of 22 languages have been declared as Scheduled languages as per the Eighth Schedule of the Indian Constitution. i The diversity of Indian language has helped in uniting the country. ii Most of the Indian are able to understand more than one language. iii Any other relevant point to be explained. Any one point to be described. **35.2 Differentiate between Scheduled and Non – Scheduled Languages.** **(1)** Scheduled languages are those which are included in the Eighth Schedule of the Indian Constitution while Non-Scheduled Languages' Include those languages which are not included in 8th Schedule of the Indian Constitution. **35.3 The fusion of languages has united the country into one cultural entity.' Explain the statement with example.** **(2)** i India manifests itself in language history and linguistic geography, ii The blend of languages, has united the country into one cultural unit. iii Languages integrate the nation. iv Any other relevant point	**1+1+2=4**

Get More Learning Materials Here : CLICK HERE www.studentbro.in

	Any two points to be explained.	
36	**<u>WHY NEWSPAPERS?</u>** **Read the given source and answer the questions that follow:** **PG 122** **36.1 Explain the main reason for publishing a newspaper by Krishnaji?** **(1)** i For useful information on every topic of local interest. ii Subjects of general utility, scientific investigation and the speculations connected with the antiquities, statistics, curiosities, history, and geography of the country were to be discussed. iii Any other relevant point. Any one point to be explained. **36.2 How was the task of native newspaper and political association seen identical to the role of opposition?** **(1)** i The role of newspapers was to critically examine the govt. policies and suggest improvements. ii The newspapers were to ensure speedy implementation of the suggested policies. iii The political association to seek to study the particular issue and to gather diverse relevant information on the nation as well. iv They also assessed the possible and desirable improvement which will surely earn it considerable influence. v Any other relevant points. Any one point to be explained. **34.3 Analyze the reasons of popularity of newspaper during 19th century ?** **(2)** i Newspaper shaped and spread new idea. ii It also shaped the nature of the debate. iii New ideas of reforming the society spread out in public. iv Different interpretation of faith was also discussed in the paper. v Government policies were critically examined through newspaper. vi It became the medium of gathering diverse knowledge and suggest improvements. vii Any other relevant points. Any two point to be explained.	**1+1+2=4**
	Section F **Map Skill Based Question**	**2+3=5**

Get More Learning Materials Here : CLICK HERE www.studentbro.in

37	(i) Two places A and B have been marked on the given outline map of India. Identify them and write their correct names on the lines drawn near them. a. The place where Mahatma Gandhi started Satyagraha for Indigo movement. b. The place where the session of Indian National Congress held in December,1920. (ii) On the same outline map of India locate and lable **any three** of the following with suitable symbol. **A. Tehri Dam** **B. Naraura Atomic Power Station** **C. Pune Software Technology Park** **D. Haldia Sea Port** **Please see the Map.**	**1+1=2** **1+1+1=3**
	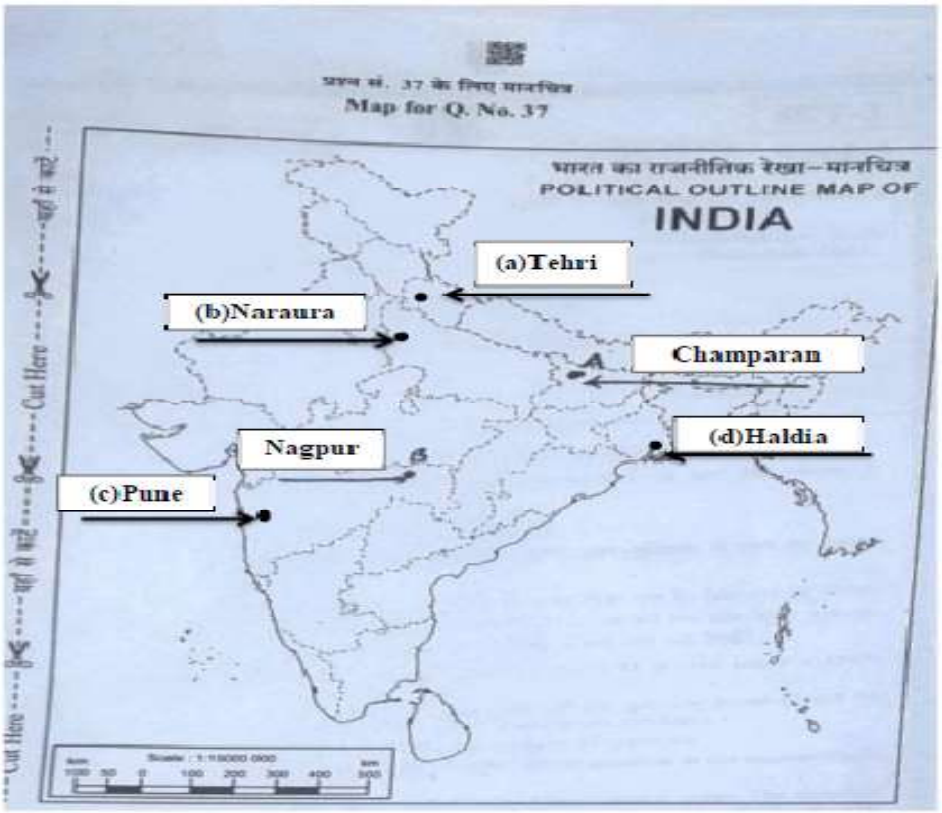	

Get More Learning Materials Here : CLICK HERE www.studentbro.in

	The following question are for Visually Impaired Candidates only in lieu of Q.No. 37. **Attempt any five questions.**	**1x5=5**
37.1	Name the place wher the session of Indian National Congress was held in,1920. **Nagpur**	**1**
37.2	Name the place where Mahatma Gandhi started Salat Satyagraha for Indigo Peasants. **Champaran.**	**1**
37.3	Name the State where Tehri Dam is located. **Uttrakhand**	**1**
37.4	Name the State where Narora nuclear plant is located. **Uttar Pradesh**	**1**
37.5	Name the State where Mumbai Software Technology Park is located. **Maharashtra**	**1**
37.6	Name the State where Haldia 'Sea port' is located. **West Bengal**	**1**

Get More Learning Materials Here : CLICK HERE www.studentbro.in